EECS/CSE 70A Network Analysis I

Homework #1

Due on or before

4/11/2017, Tuesday 5 pm at ELH 110

Problem 1:

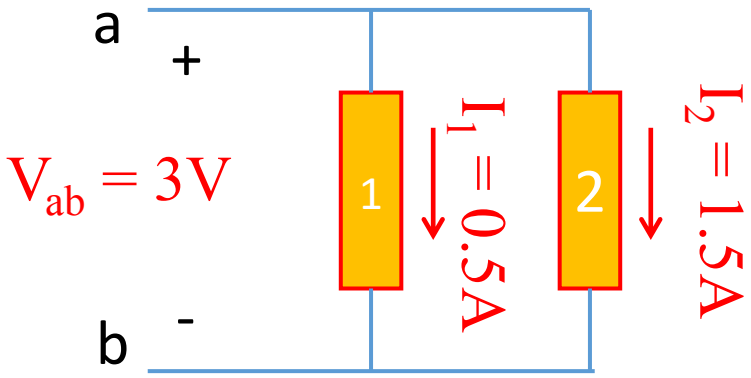

Find the power absorbed or supplied by each element.

Problem 2:

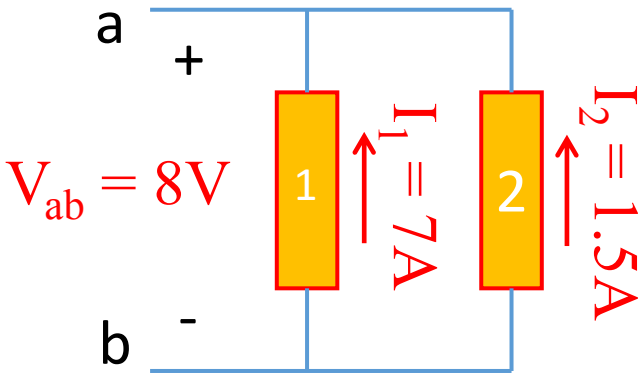

Find the power absorbed or supplied by each element.

Problem 3:

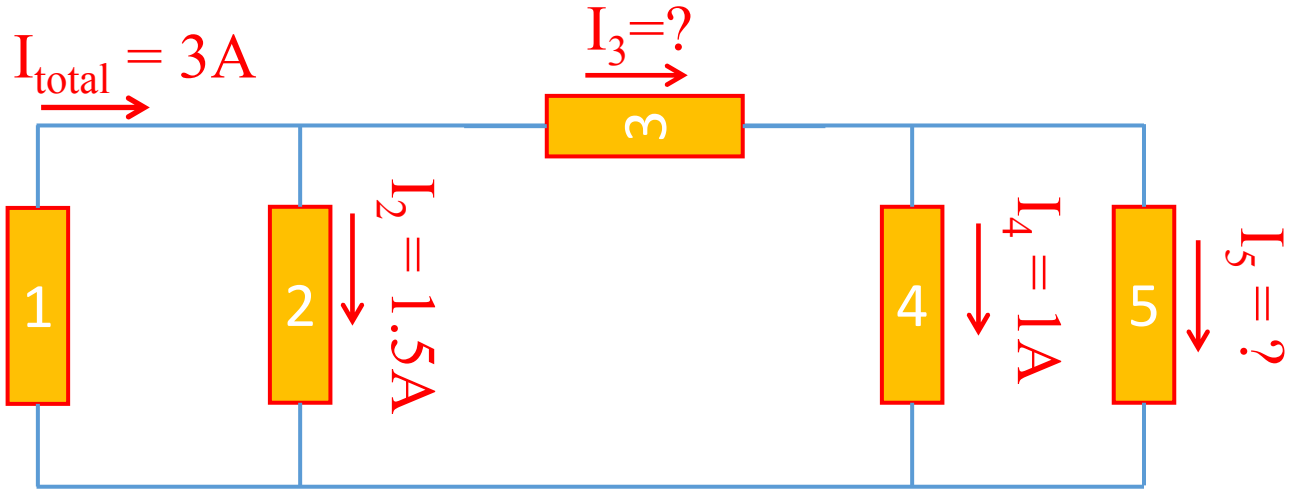

Find the current I_3 and I_5 flowing through elements 3 and 5.

Problem 4:

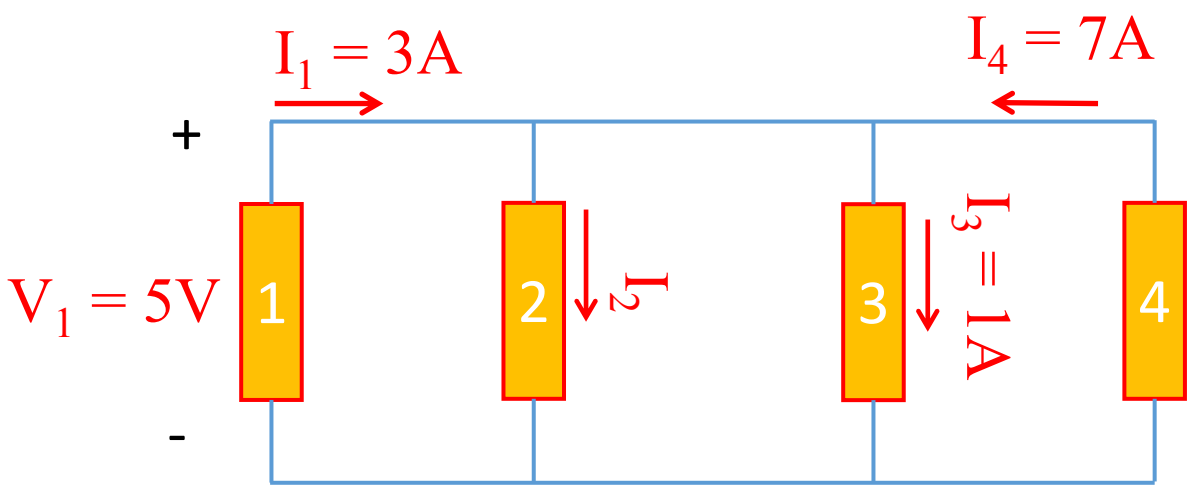

a) Find I_2

b) Find the power absorbed or supplied by each element.

c) Is element 1 a source or a sink? Repeat for elements 2, 3 and 4.